Nombre:

Fecha:

El cuadrado

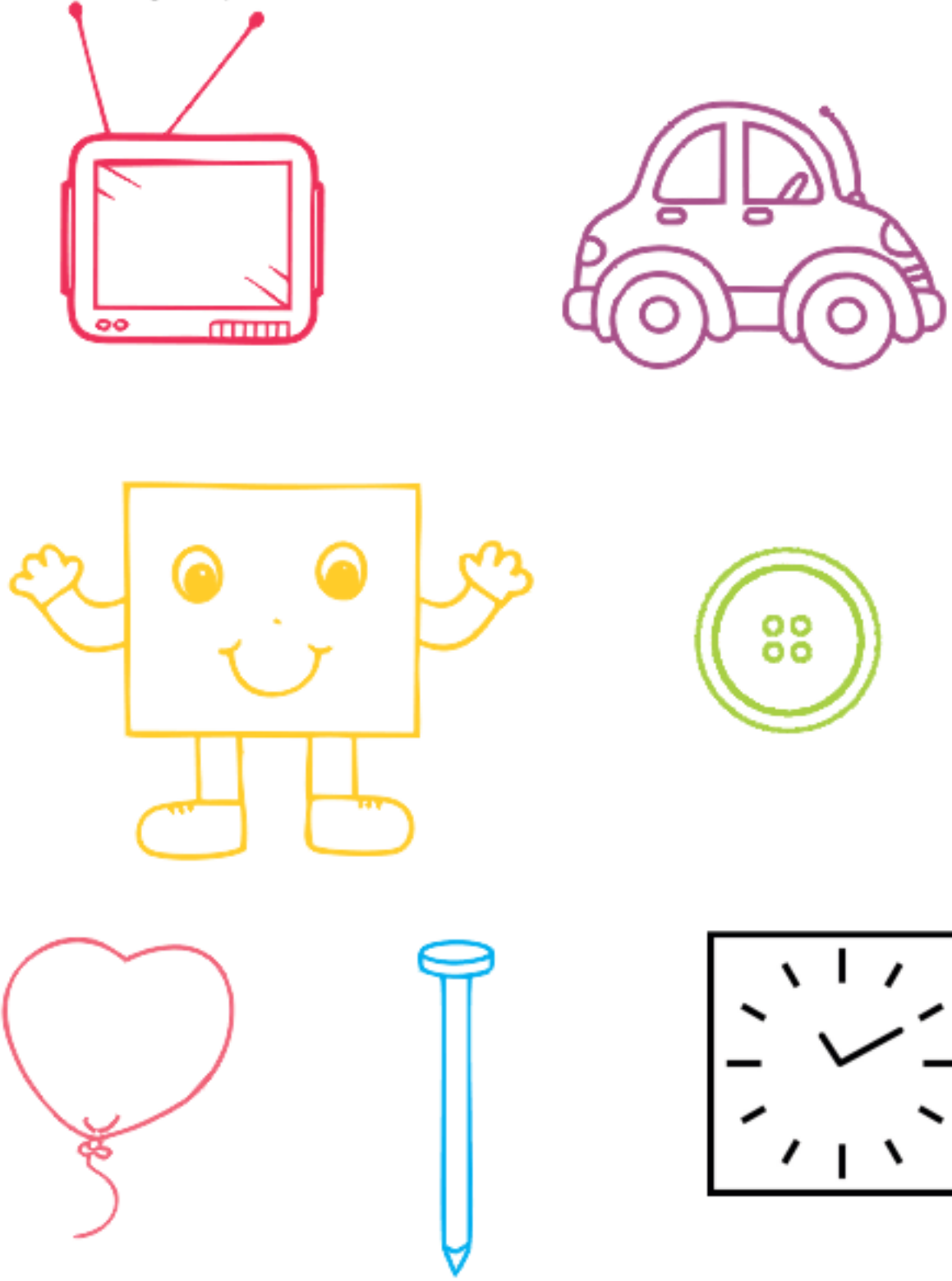

Pinta sólo las figuras que tienen la forma del cuadrado.

©Copyright materialdeaprendizaje.com

EL CUADRADO

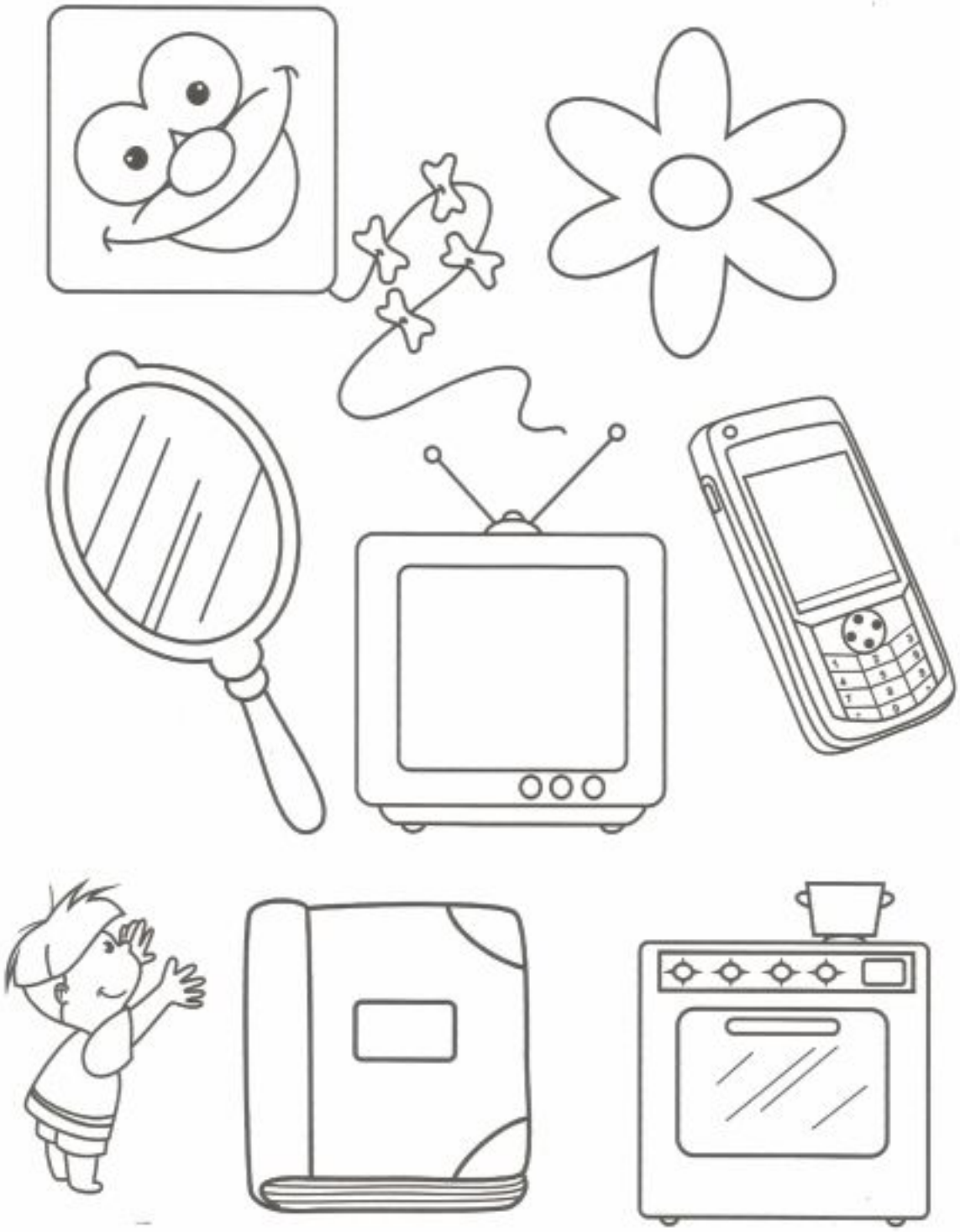

PINTA *sólo las figuras que tienen la forma del cuadrado.*

Ficha para preescolar

Autor: Jenniffer Germosen

Nombre:

Fecha:

Percepción visual

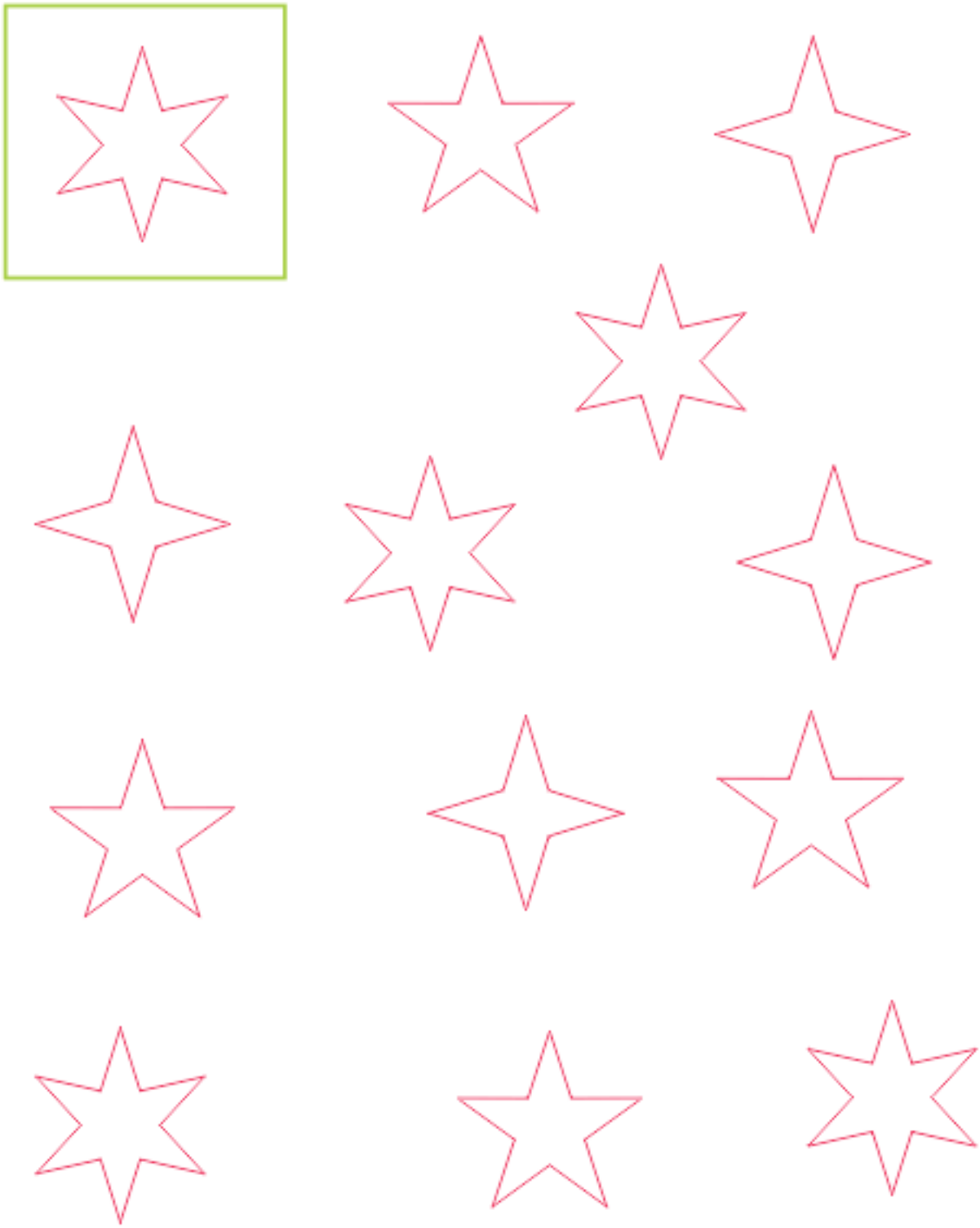

Encierra las figuras que son iguales al modelo.

©Copyright materialdeaprendizaje.com

PERCEPCIÓN VISUAL

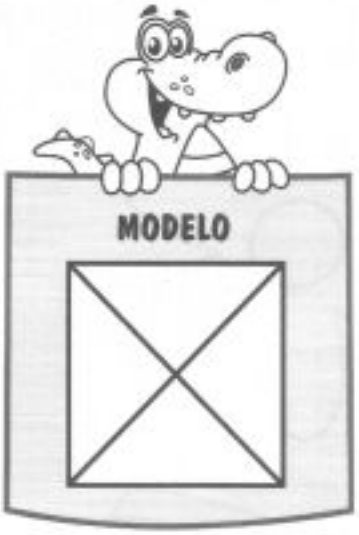

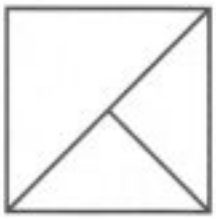

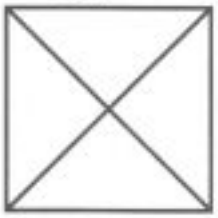

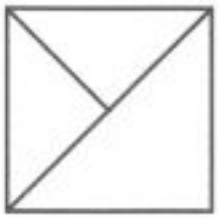

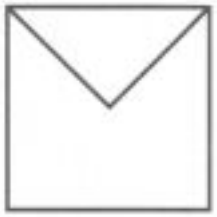

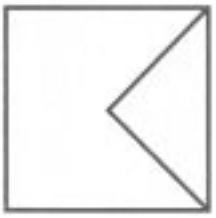

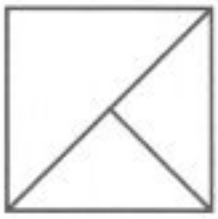

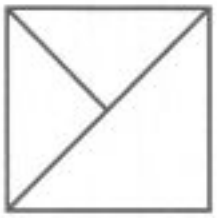

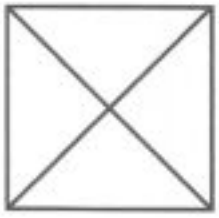

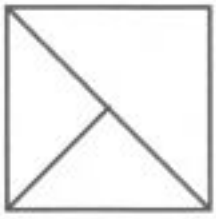

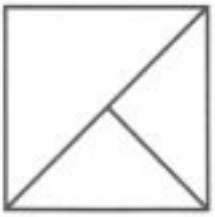

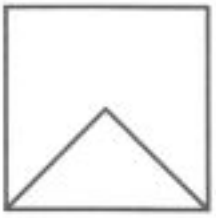

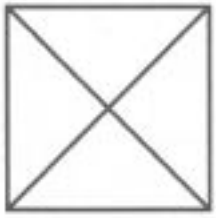

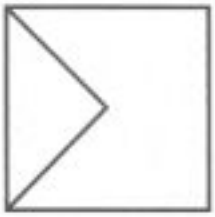

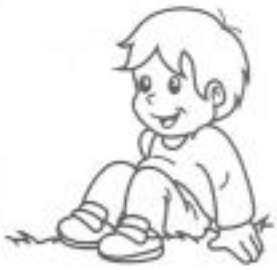

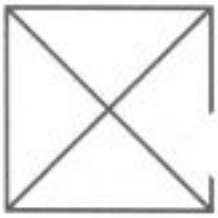

ENCIERRA *las figuras que son iguales al modelo.*

SECUENCIAS DE FORMA

DIBUJA las figuras de acuerdo a la secuencia.

1

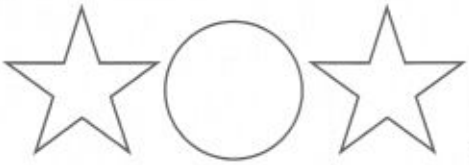

2

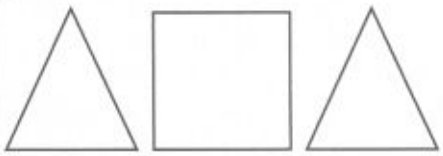

3

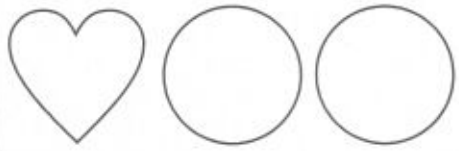

4

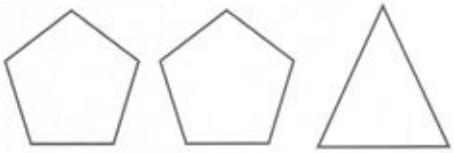

CONTEO DE CUBOS

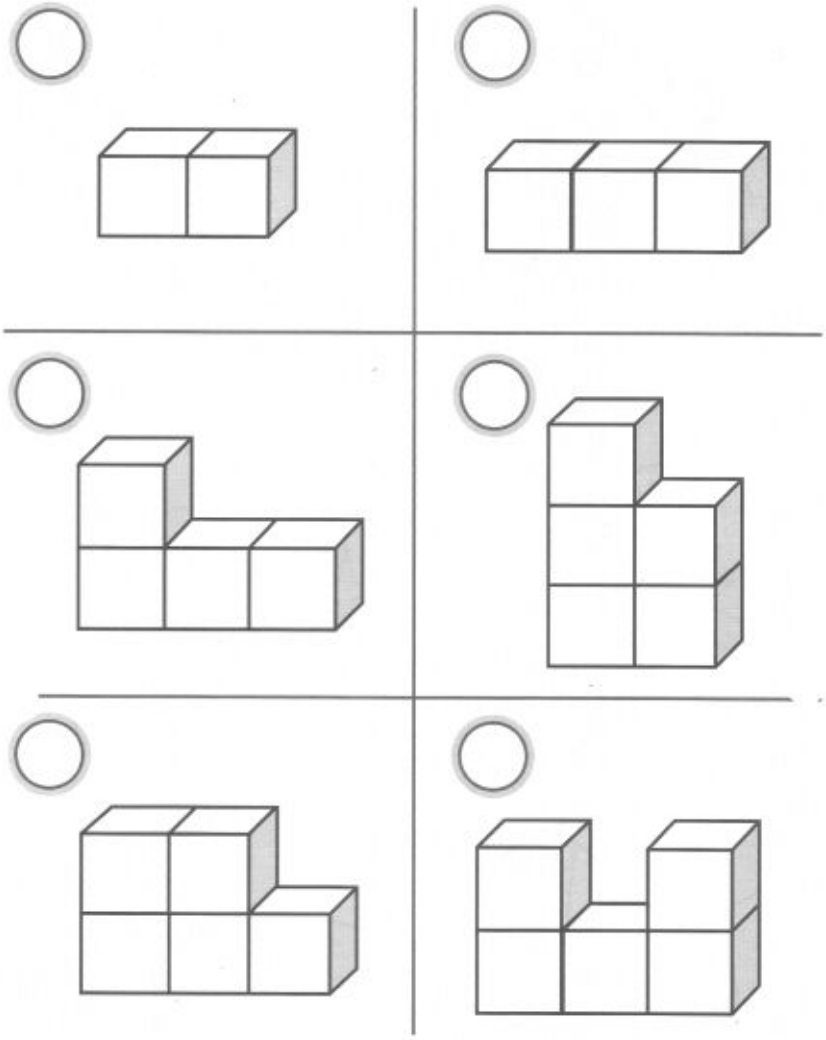

CUENTA y ESCRIBE el número de cubos que encuentres en cada ejercicio.

RAZONAMIENTO MATEMÁTICO

SECUENCIAS DE TAMAÑO

DIBUJA *las figuras de acuerdo a la secuencia.*

1

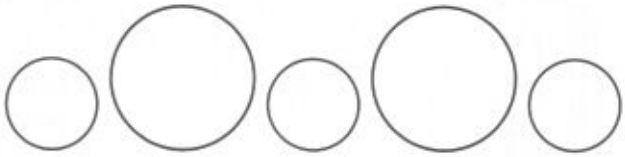

2

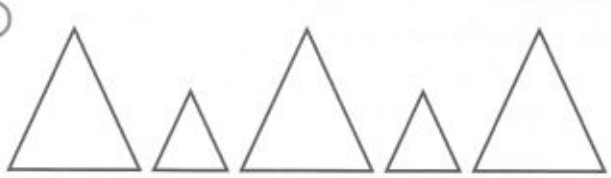

3

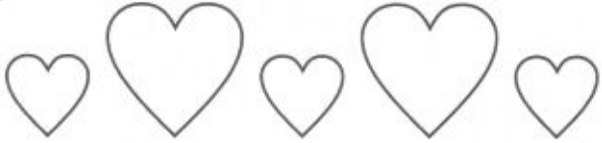

4

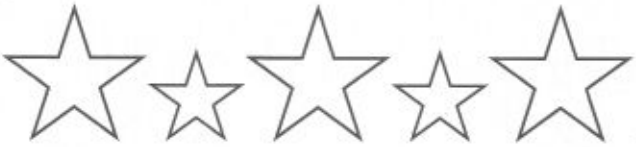

RAZONAMIENTO MATEMÁTICO

POCO - MUCHO - NINGUNO

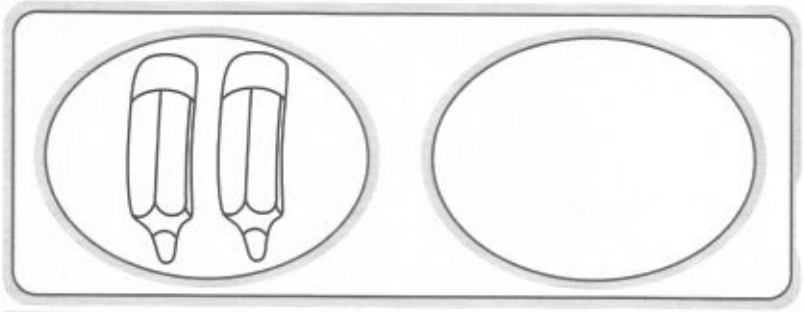

1 MARCA el conjunto que tiene NINGUNA unidad:

2 COLOREA el conjunto que tiene POCOS elementos:

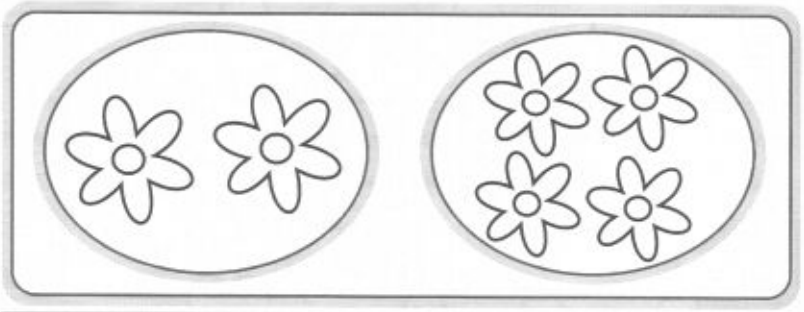

3 COLOREA el conjunto que tiene MUCHOS elementos:

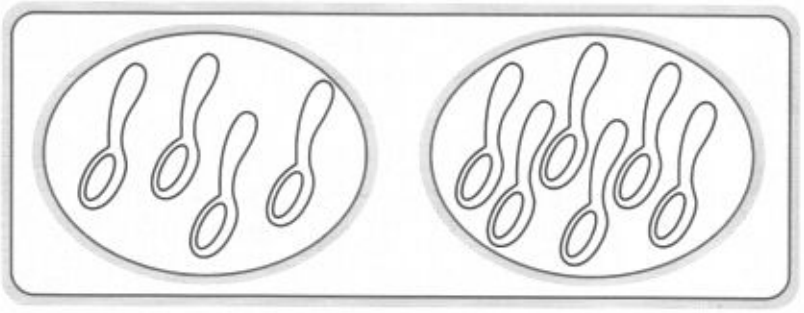

RAZONAMIENTO MATEMÁTICO

POCOS - MUCHOS

COLOREA los conjuntos donde hay POCOS y marca donde hay MUCHOS.

1

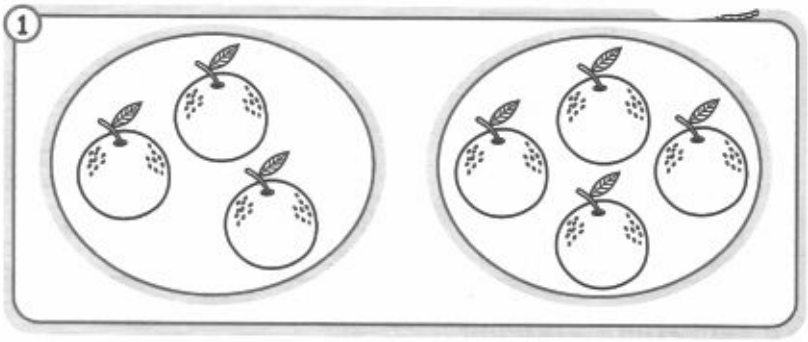

2

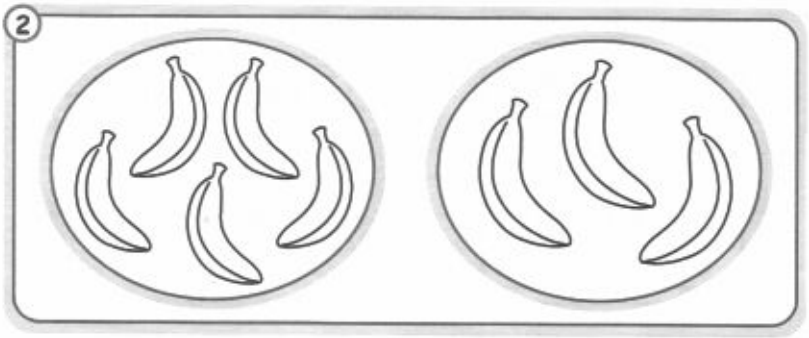

3

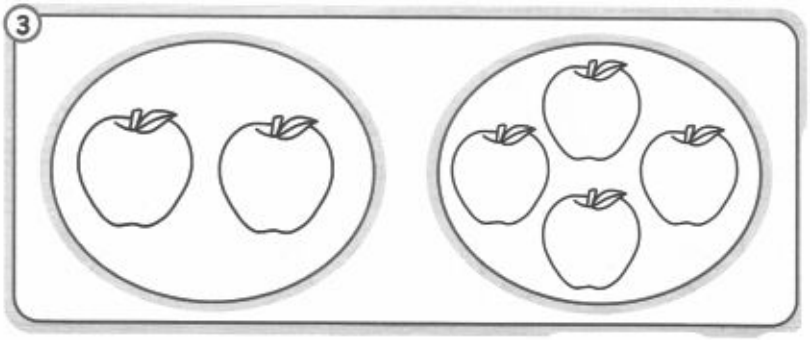